PrimaryTools.co.uk

Ma

YEAR 7

LEVELS 3–4

2006

Year 7 mathematics test

Paper 1

Calculator **not** allowed

Please read this page, but do not open your booklet until your teacher tells you to start. Write your name and the name of your school in the spaces below.

First name _____

Last name _____

School _____

Remember

- The test is 45 minutes long.
- You **must not** use a calculator for any question in this test.
- You will need: pen, pencil, rubber, ruler and tracing paper (optional).
- This test starts with easier questions.
- Try to answer all the questions.
- Write all your answers and working on the test paper – do not use any rough paper. Marks may be awarded for working.
- Check your work carefully.
- Ask your teacher if you are not sure what to do.

For marker's use only

Total marks	

PrimaryTools.co.uk

PrimaryTools.co.uk

Instructions

Answers

This means write down your answer or show your working and write down your answer.

Calculators

You **must not** use a calculator to answer any question in this test.

PrimaryTools.co.uk

PrimaryTools.co.uk

1 Write the total amounts.

The first one is done for you.

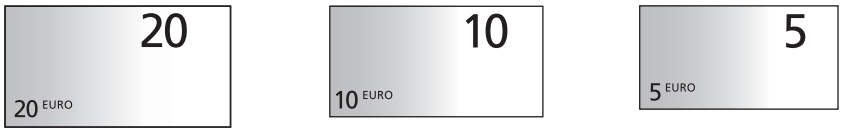

Total amount: *35* euros

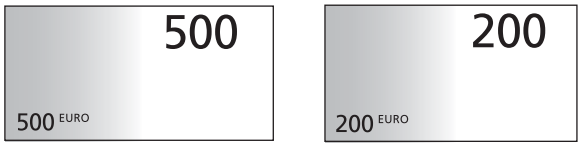

Total amount: _____ euros

1 mark

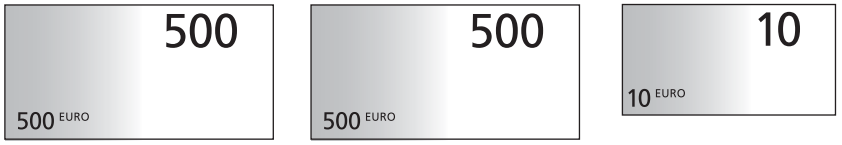

Total amount: _____ euros

1 mark

PrimaryTools.co.uk

PrimaryTools.co.uk

2

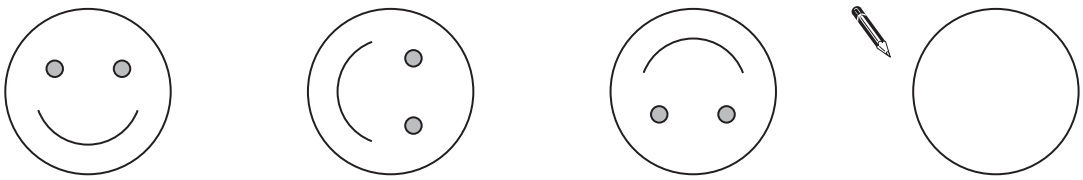

The diagram shows a rotating face.

The face rotates clockwise through one right angle each time.

Complete the last face.

1 mark

3 Nisha writes:

538 + 46 = 585

Show why Nisha is **wrong**.

1 mark

PrimaryTools.co.uk

PrimaryTools.co.uk

4

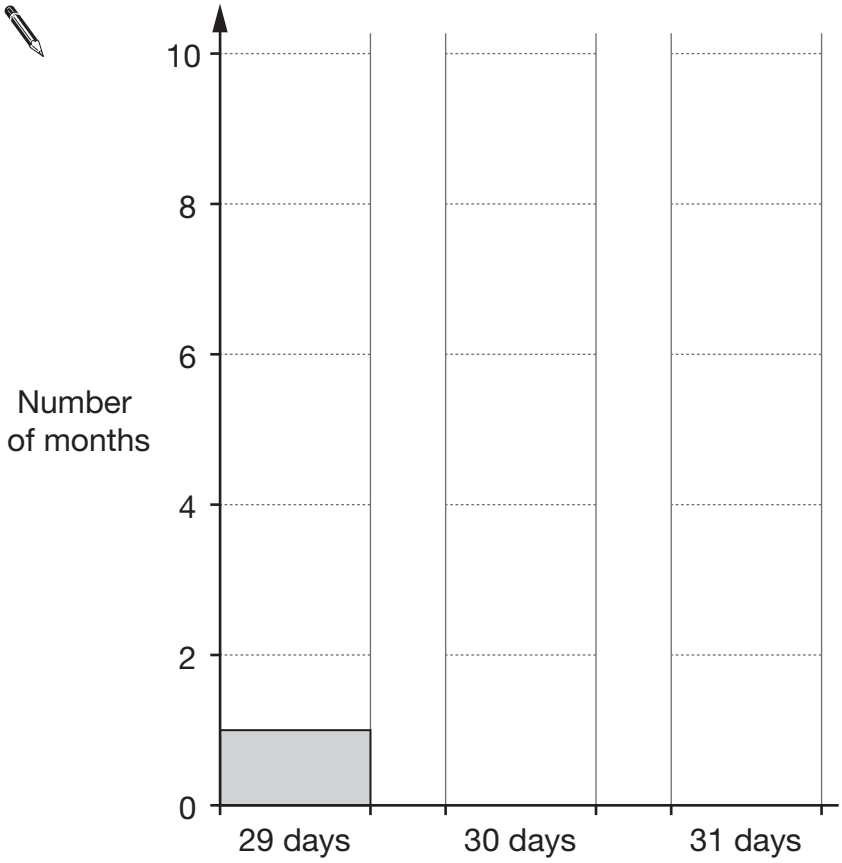

In a leap year:

1 month has 29 days

4 months have 30 days

7 months have 31 days

Complete the bar chart to show this information.

2 marks

PrimaryTools.co.uk

PrimaryTools.co.uk

5 (a) Write the missing numbers in the boxes.

The first one is done for you.

98	+ 1 →	*99*
98	+ 10 →	
98	+ 100 →	
98	+ 1000 →	

2 marks

(b) Now write the missing number in the box below.

98	× 10 →	

1 mark

PrimaryTools.co.uk

PrimaryTools.co.uk

6

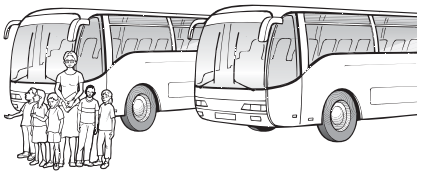

(a) Buses leave Ashtown every **15 minutes**.

Write the missing time in the timetable below.

Ashtown	09 25	09 40	09 55	_____

1 mark

(b)

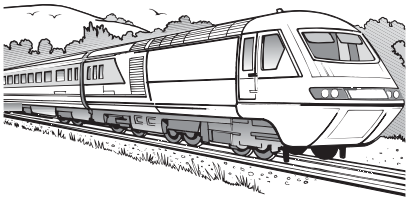

Trains leave Ashtown every **20 minutes**.

Write the missing time in the timetable below.

Ashtown	_____	13 15	13 35	13 55

1 mark

PrimaryTools.co.uk

PrimaryTools.co.uk

7

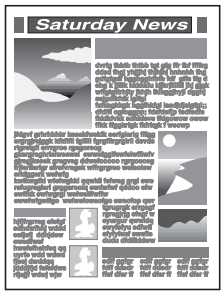

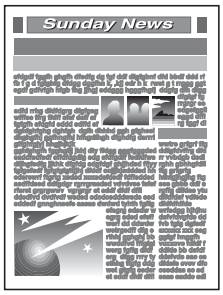

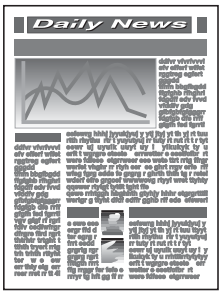

Every day Mrs Patel buys one newspaper.

The newspapers cost more on Saturdays and Sundays than on weekdays.

Saturday
£1

Sunday
£1.20

Monday to Friday
50p each day

In **one week**, what is the total cost of her newspapers?

£

1 mark

PrimaryTools.co.uk

PrimaryTools.co.uk

8 Look at these numbers.

5	$7\frac{1}{2}$	9	$12\frac{1}{2}$	17	$22\frac{1}{2}$

(a) Which two of these numbers **add up to 20**?

1 mark

(b) Which two of these numbers have a **difference of 10**?

1 mark

PrimaryTools.co.uk

PrimaryTools.co.uk

9 Write the missing numbers in these multiplication grids.

×	3	5
6	18	30
4	12	_____

_____
1 mark

×	_____	_____
_____	24	15
_____	16	10

_____
_____
2 marks

PrimaryTools.co.uk

PrimaryTools.co.uk

10 This sequence of numbers **goes up** in **10s**.

71 81 91 101 111

(a) A different sequence of numbers **goes up** in **40s**.

Write the missing numbers in this sequence.

( ) 805 845 885 ( )

1 mark

1 mark

(b) Another sequence of numbers **goes down** in **15s**.

Write the missing numbers in this sequence.

45 30 15 ( ) ( )

1 mark

1 mark

PrimaryTools.co.uk

PrimaryTools.co.uk

11 The table shows information about 10 plants.

Plant	Colour of flowers	Height of plant (cm)
A	pink	70
B	red	120
C	pink	60
D	red	110
E	blue	80
F	white	40
G	pink	50
H	white	60
I	pink	80
J	white	60

(a) What is the **most common** height of the plants?

_____ cm

1 mark

(b) How many of the plants have **pink** flowers and are **less than 70cm** in height?

_____

1 mark

(c) The tallest plant is **greater than 1 metre** in height.

How many centimetres greater?

_____ cm

1 mark

PrimaryTools.co.uk

PrimaryTools.co.uk

12 Write a number in each box to make the calculations correct.

The first one is done for you.

$3 + 11 = 4 + \boxed{10}$

$15 + 8 = 5 + \boxed{}$ 1 mark

$40 - 10 = 50 - \boxed{}$ 1 mark

$30 \div 3 = 300 \div \boxed{}$ 1 mark

PrimaryTools.co.uk

PrimaryTools.co.uk

13 Sam uses 8 cubes to make this shape.

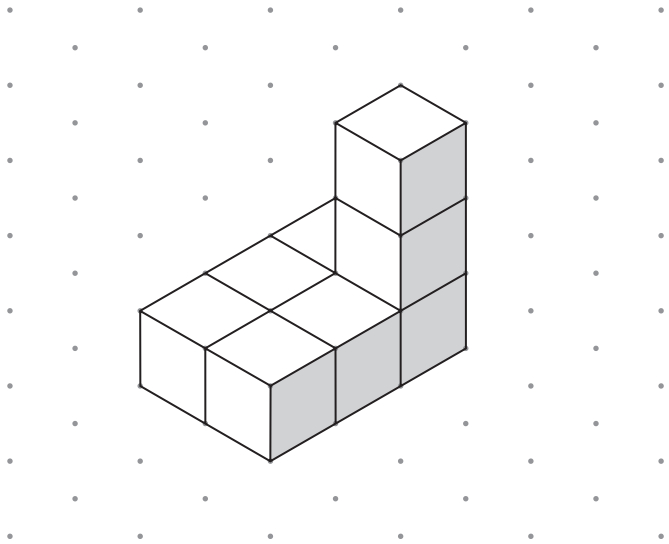

He adds more cubes to make this cuboid.

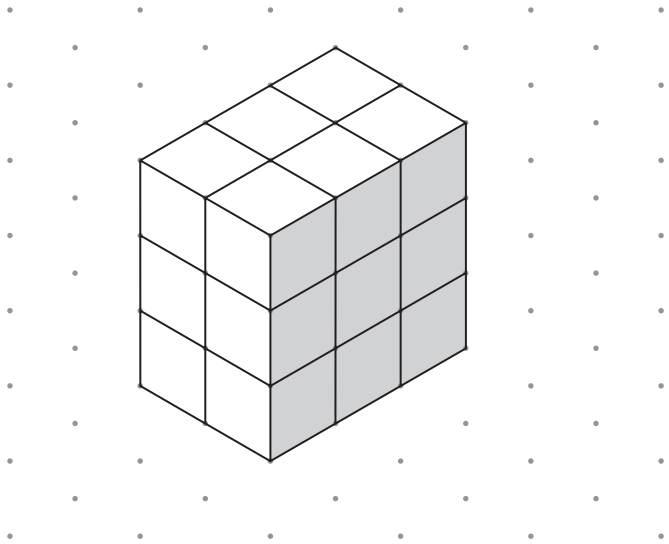

How many **more** cubes does he add to make this cuboid?

_____

1 mark

PrimaryTools.co.uk

PrimaryTools.co.uk

14

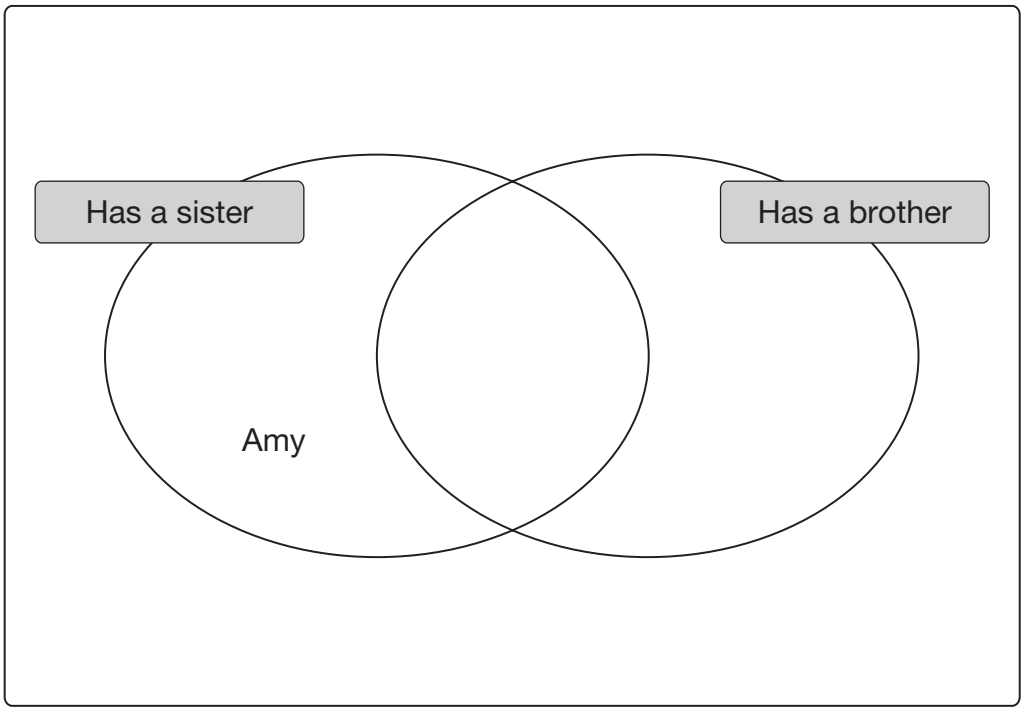

Ali asked four people:

Do you have a sister?
Do you have a brother?

The answers are shown in the table below.

	Has a sister	Has a brother
Amy	Yes	No
John	No	Yes
Gill	Yes	Yes
Fred	No	No

Write the names John, Gill and Fred in the correct places on the diagram below.

2 marks

PrimaryTools.co.uk

PrimaryTools.co.uk

15

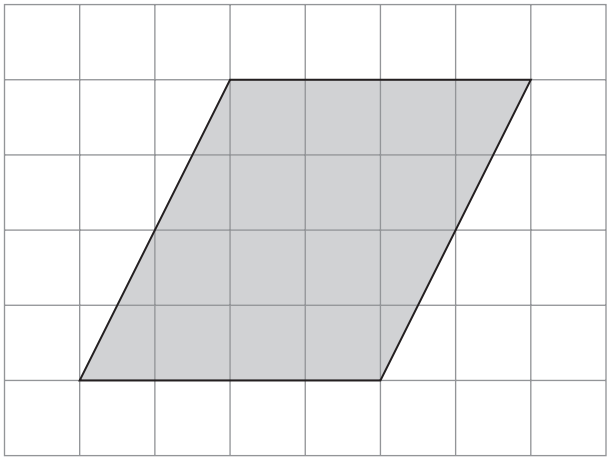

Look at the shaded shape on the square grid.

For each statement below, tick (✓) to show if it is True or False.

	True	False
The shaded shape is a quadrilateral.	☐	☐
The shaded shape has four equal sides.	☐	☐
The shaded shape has four equal angles.	☐	☐
The shaded shape has two pairs of parallel sides.	☐	☐

2 marks

PrimaryTools.co.uk

PrimaryTools.co.uk

16 Write the missing numbers.

$\frac{1}{5}$ of 20 = ☐

1 mark

$\frac{3}{4}$ of 20 = ☐

1 mark

PrimaryTools.co.uk

PrimaryTools.co.uk

17 A café sells coffee and toast.

1 cup of coffee 1 slice of toast	1 cup of coffee 2 slices of toast
Cost £1.30	Cost £1.70

How much does **1 cup of coffee** cost?

_____ p

1 mark

PrimaryTools.co.uk

PrimaryTools.co.uk

18

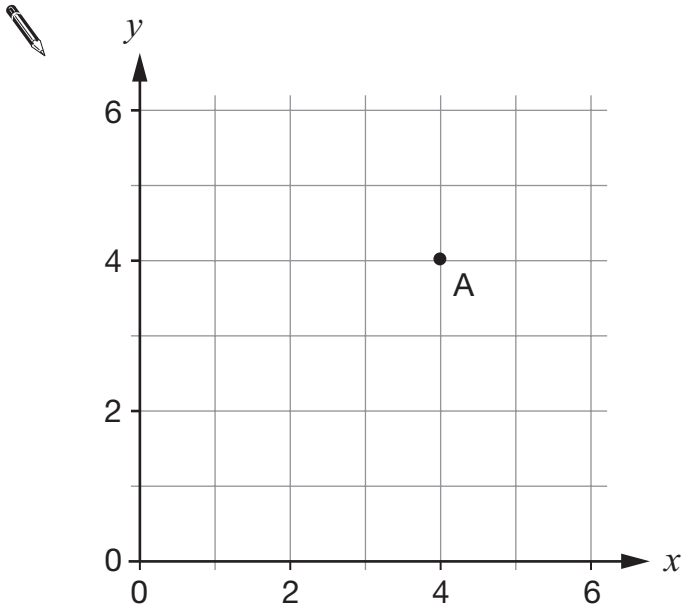

Point A is marked on the grid.

The coordinates of A are (4, 4)

1 mark

Mark **one point** on the grid that has:

an x coordinate that is **equal to 4**, and

a y coordinate that is **greater than 4**

PrimaryTools.co.uk

PrimaryTools.co.uk

19

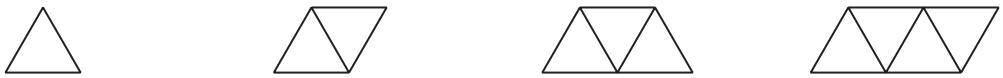

Jo places equilateral triangles in straight lines to make this sequence.

shape number 1 | shape number 2 | shape number 3 | shape number 4

(a) Which word below describes **shape number 3**? Put a ring round it.

parallelogram rhombus pentagon trapezium

1 mark

(b) Look at the table below.

Shape number	Perimeter
1	3cm
2	4cm
3	5cm
4	6cm

Jo makes **shape number 15**

What is the **perimeter** of shape number 15?

_____ cm

1 mark

PrimaryTools.co.uk

PrimaryTools.co.uk

20

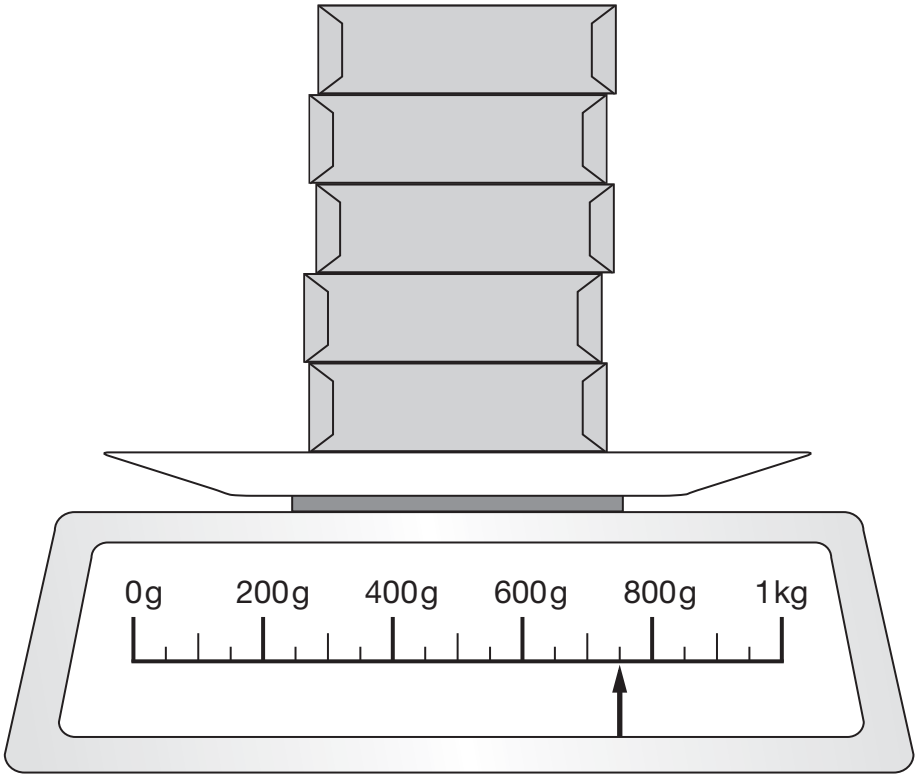

Look at the diagram.

The scale shows how much **five** parcels weigh.

All the parcels weigh the **same**.

How much does **one** parcel weigh?

_____ g

2 marks

PrimaryTools.co.uk

PrimaryTools.co.uk

END OF TEST

PrimaryTools.co.uk

PrimaryTools.co.uk

END OF TEST

PrimaryTools.co.uk

PrimaryTools.co.uk

© Qualifications and Curriculum Authority 2006
QCA, 83 Piccadilly, London W1J 8QA

QCA/06/1914 (pupil pack)
QCA/06/1913 (teacher pack)

270063

PrimaryTools.co.uk