PrimaryTools.co.uk

MATHEMATICS

YEAR 3

TEST 3a

LEVELS 2–3

CALCULATOR **NOT** ALLOWED

Total marks

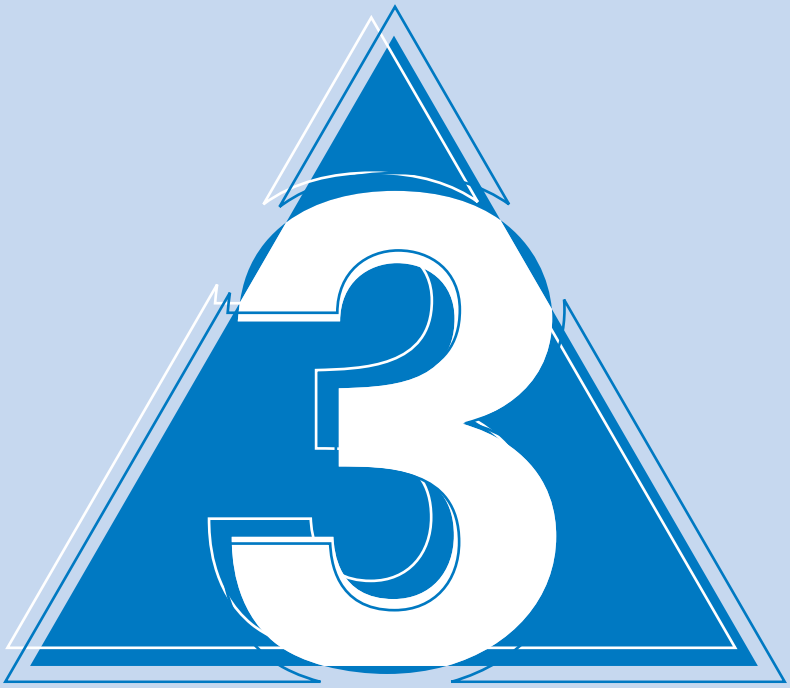

Name	
Class	
School	
Date	

PrimaryTools.co.uk

PrimaryTools.co.uk

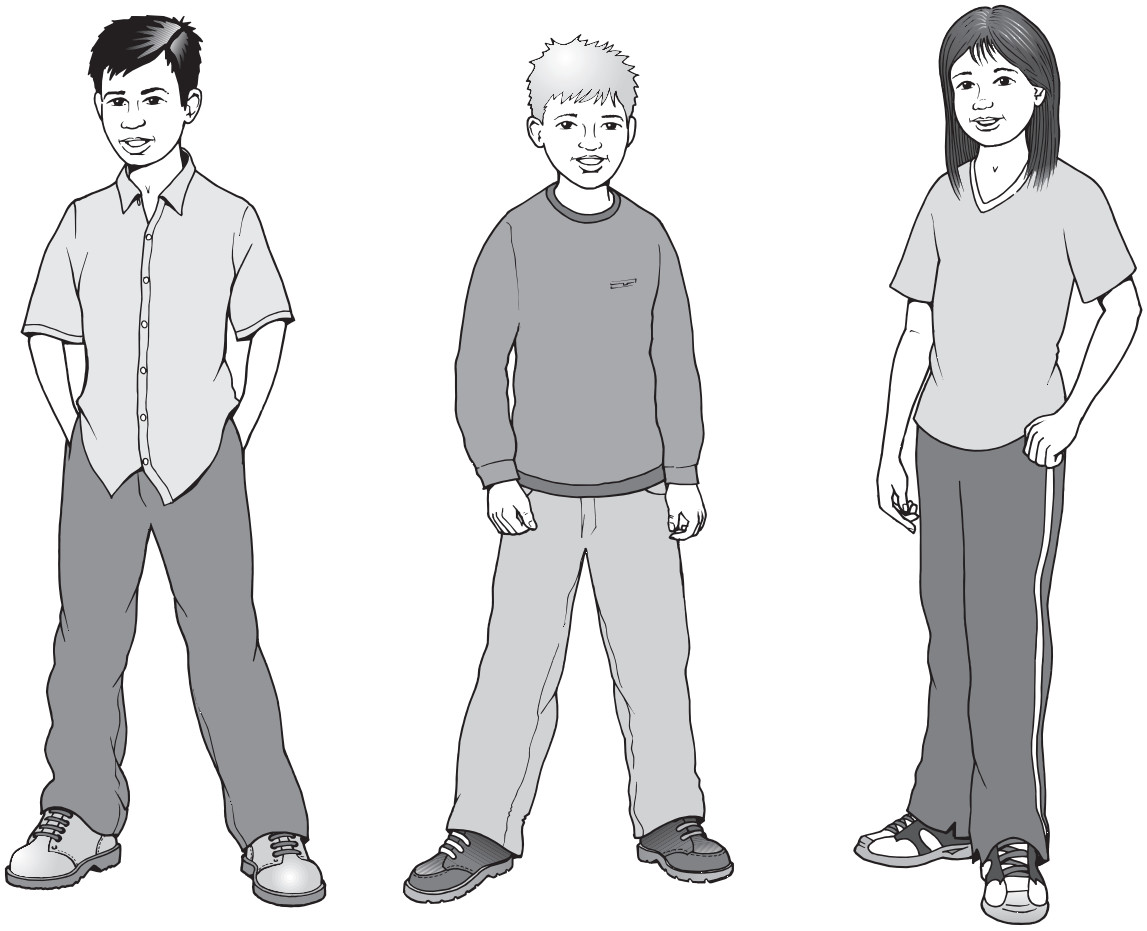

Vijay Dan Sarah

PrimaryTools.co.uk

PrimaryTools.co.uk

Getting started

This shows you where you need to put each answer.

Some questions have an answer box like this:

Show how you work it out.

For these questions you may get a mark for showing your working.

Practice question

Calculate **17 + 12**

PrimaryTools.co.uk

PrimaryTools.co.uk

1 Calculate **36 + 23**

1

1 mark

2 Dan buys a toy that costs **60p**.

He pays the 60p with **three** coins.

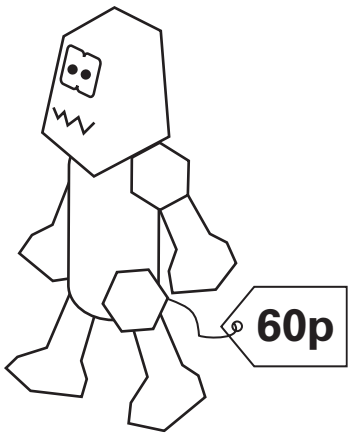

Circle **three** coins that he could use.

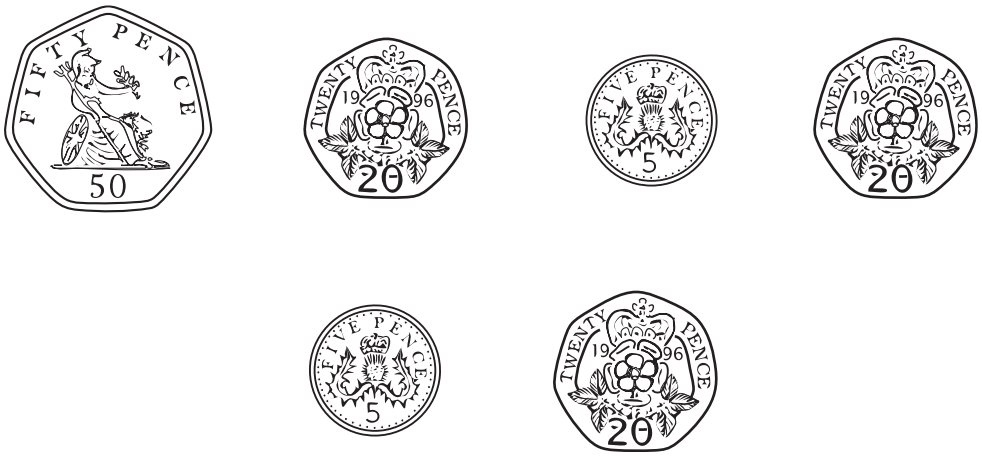

2

1 mark

PrimaryTools.co.uk

PrimaryTools.co.uk

3

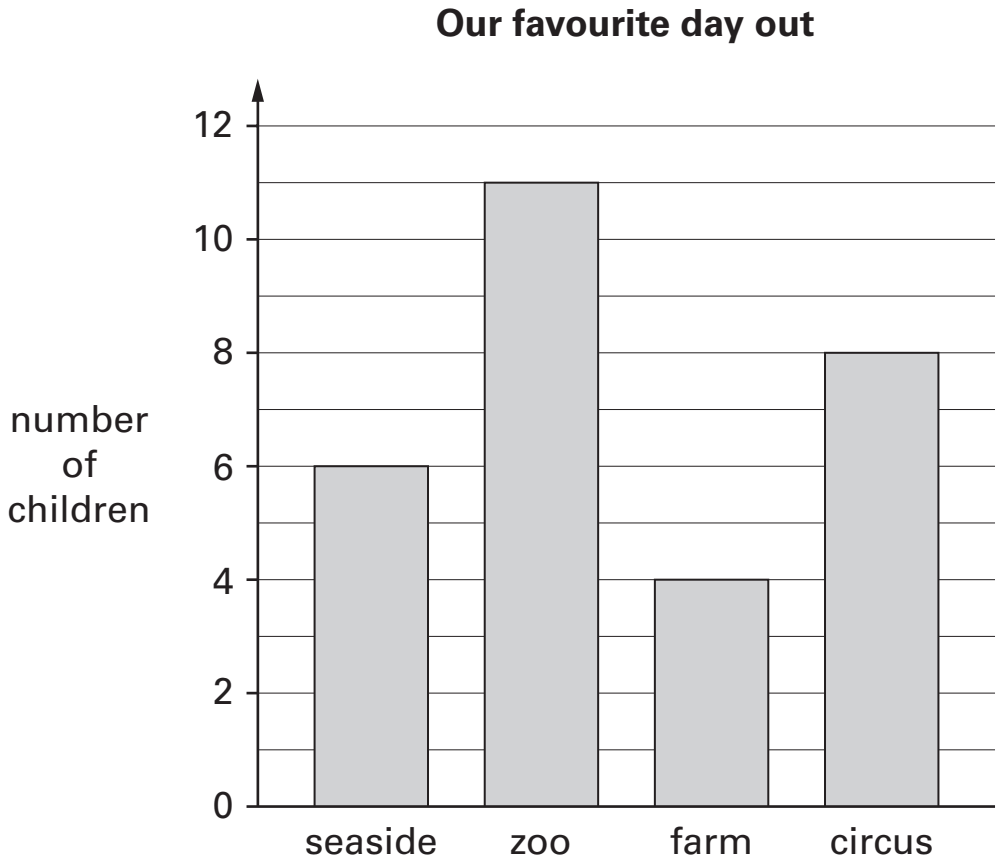

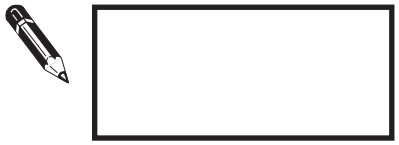

The children in Vijay's class vote for their favourite day out.

Here are their results.

How many children vote for the zoo?

3

1 mark

5

Total out of 3

PrimaryTools.co.uk

PrimaryTools.co.uk

4

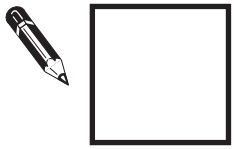

Write in the missing number.

+ 3 = 63

4

1 mark

5

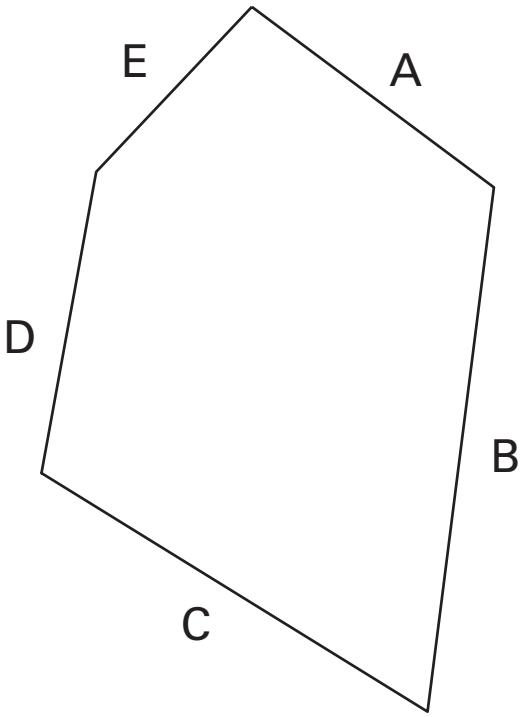

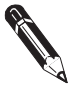

Here is a shape.

Two sides of the shape are the same length.

Use a ruler to find them.
Write their letters.

_____ and _____

5

1 mark

PrimaryTools.co.uk

PrimaryTools.co.uk

6 Write these numbers in order.

108 91 121 89 98

smallest				largest

6

1 mark

7

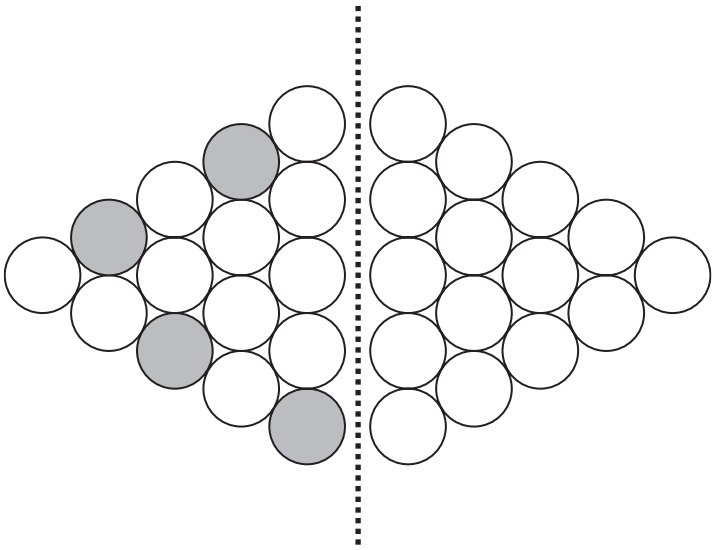

Complete the reflection of this pattern in the mirror line.

mirror line

7

1 mark

Total out of 4

PrimaryTools.co.uk

PrimaryTools.co.uk

8

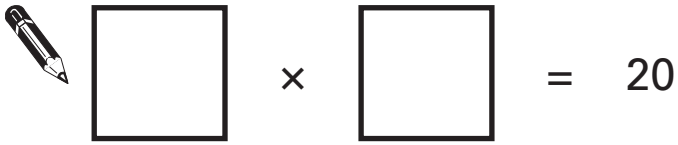

Write a number in each box to make this correct.

8

1 mark

9

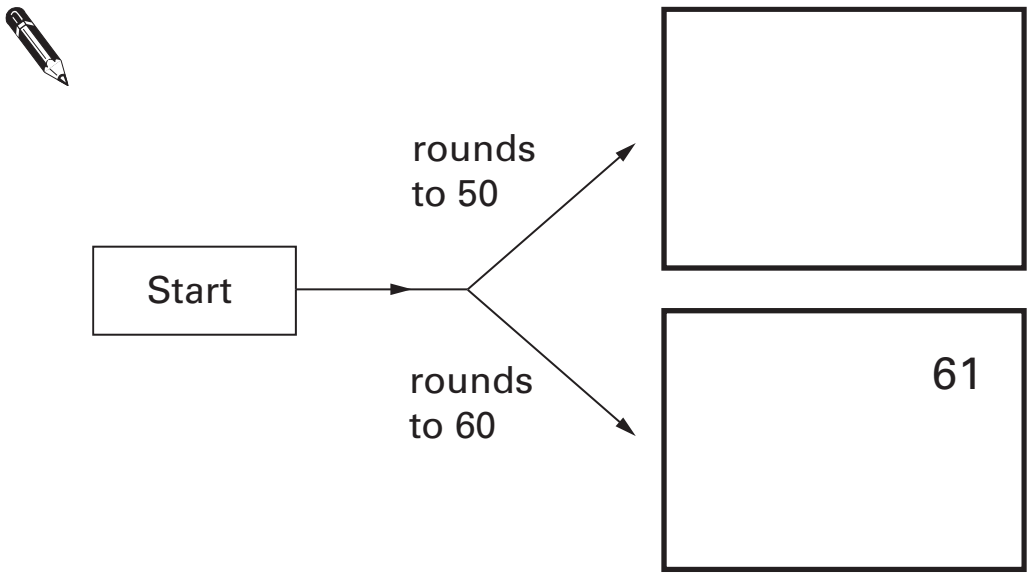

Here is a diagram for rounding numbers to the **nearest 10**

Write these numbers in the correct boxes.

One has been done for you.

~~61~~ 48 59 52

9

1 mark

PrimaryTools.co.uk

PrimaryTools.co.uk

10

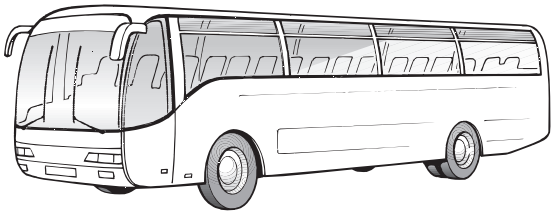

54 children get on a coach.

23 of them are girls.

How many are boys?

10a

1 mark

The coach leaves school at this time. **9 : 30**

It gets back to school **three hours** later.

At what time does it get back?

:

10b

1 mark

Total out of 4

PrimaryTools.co.uk

PrimaryTools.co.uk

11

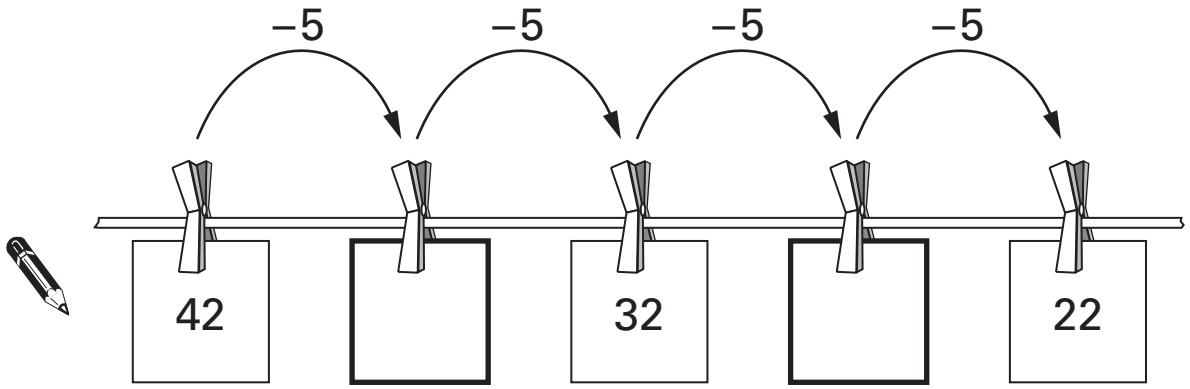

Write in the missing numbers.

11

1 mark

12

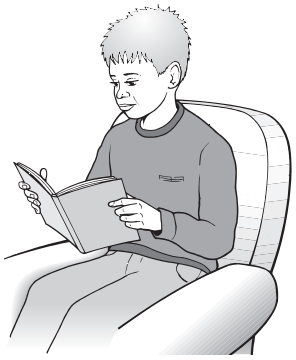

Dan's book has **42** pages.

Dan has read **about half** the number of pages.

About how many pages could this be?
Circle the number.

10 20 30 40 50

12

1 mark

PrimaryTools.co.uk

PrimaryTools.co.uk

13

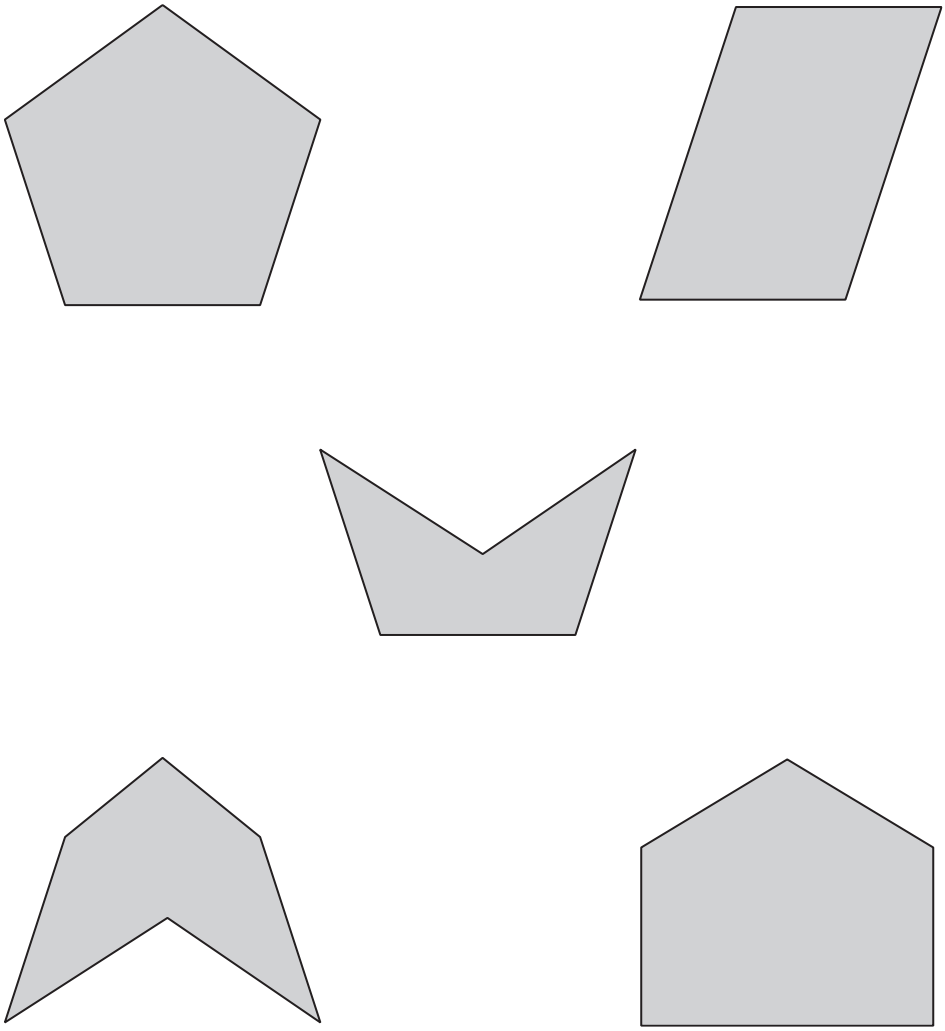

Put a tick (✓) in each of the **pentagons**.

13

1 mark

Total out of 3

PrimaryTools.co.uk

PrimaryTools.co.uk

14

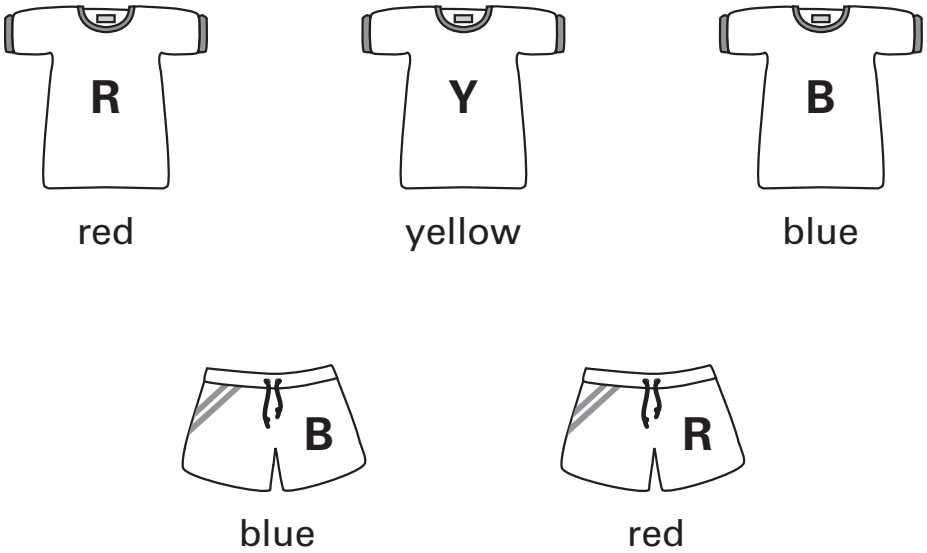

Vijay has these t-shirts and shorts.

He can choose which t-shirt and shorts to wear.
Complete the table to show all the different ways.

One has been done for you.

t-shirt	shorts
R	B

14i

14ii

2 marks

PrimaryTools.co.uk

PrimaryTools.co.uk

15 This rectangle has **4** small squares inside.

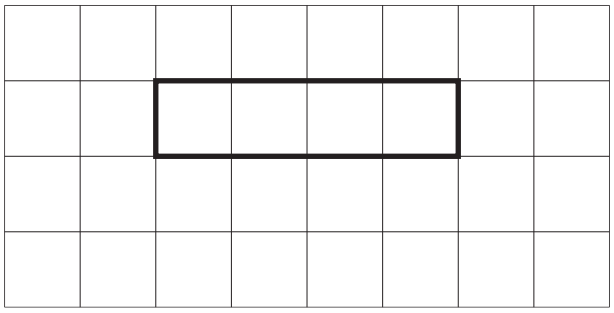

Draw a rectangle that has **12** small squares inside.

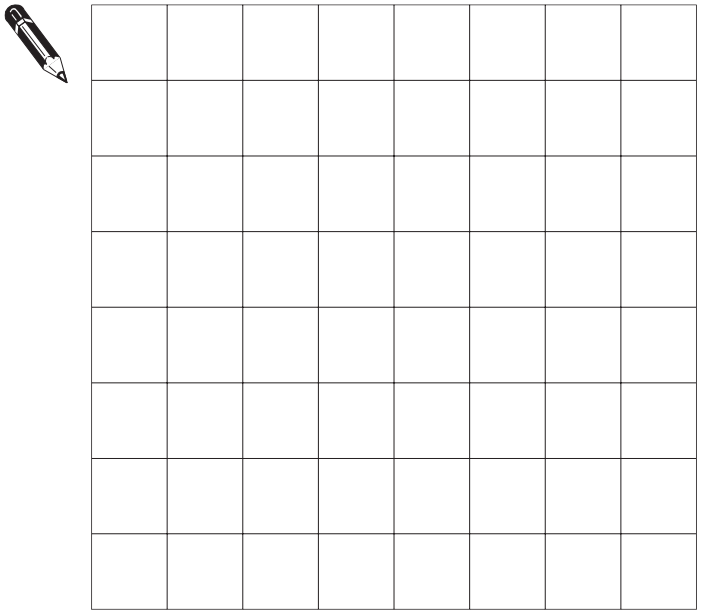

15

1 mark

Total out of 3

PrimaryTools.co.uk

PrimaryTools.co.uk

16

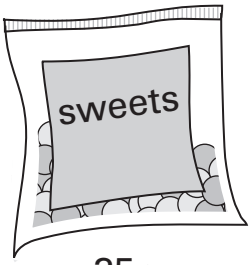

35p

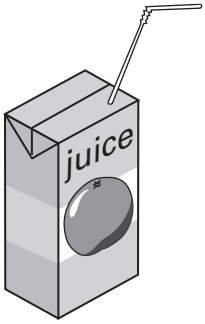

30p

Sarah has **90p**.

She buys a packet of sweets and a carton of juice.

How much money does **she have left**?

Show how you work it out.

p

16i

16ii

2 marks

PrimaryTools.co.uk

PrimaryTools.co.uk

17 Calculate **14 × 4**

17

1 mark

18

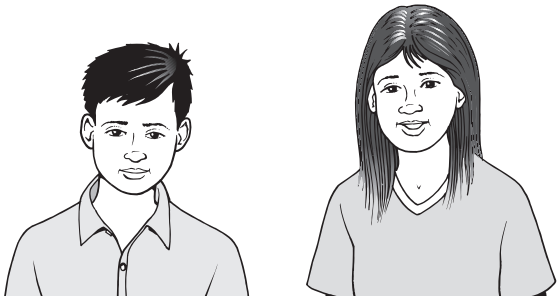

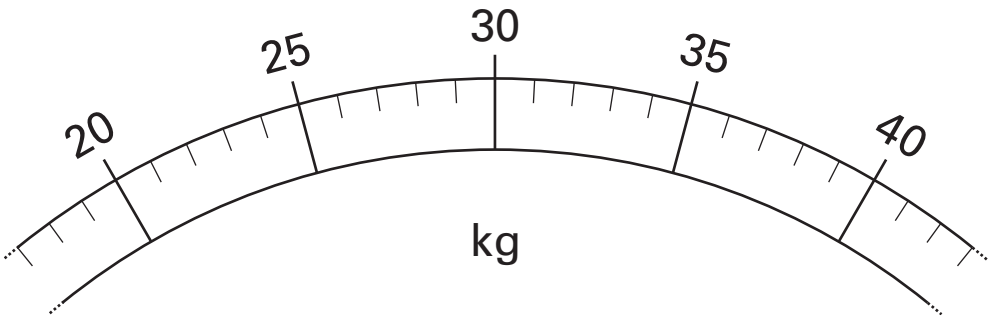

Vijay weighs 29 kilograms.

Sarah weighs 8 kilograms **more** than Vijay.

Draw an arrow (↑) on the scale to show how much **Sarah** weighs.

18

1 mark

Total out of 4

PrimaryTools.co.uk

PrimaryTools.co.uk

19

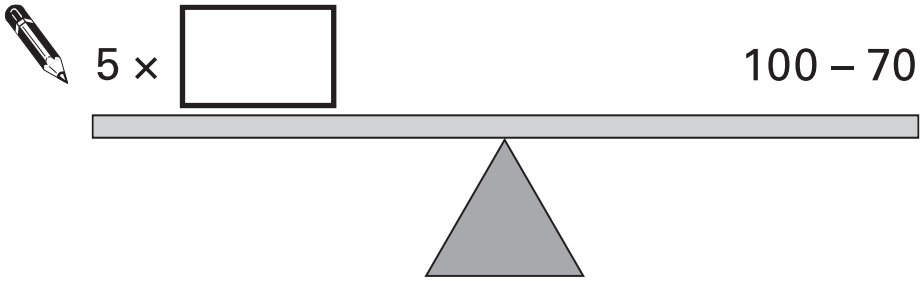

Each side of the number balance has the same answer.

Write in the missing number.

19

1 mark

20 Circle **all** the numbers that are **multiples of four**.

8 24 5 30 12

20

1 mark

PrimaryTools.co.uk

PrimaryTools.co.uk

21 This chart shows the number of children at a school.

Write in the missing number on the chart.

Class	Boys	Girls	**Total**
A	卌 卌 |||	卌 卌 卌	28
B	卌 卌 ||||	卌 卌 卌 ||	31
C	卌 卌 卌	卌 卌 ||||	29
D	卌 卌 |||	卌 卌 ||	

21a

1 mark

In which classes are there more boys than girls?

Class _____ and Class _____

21b

1 mark

Total out of 4 _____

PrimaryTools.co.uk

PrimaryTools.co.uk

22

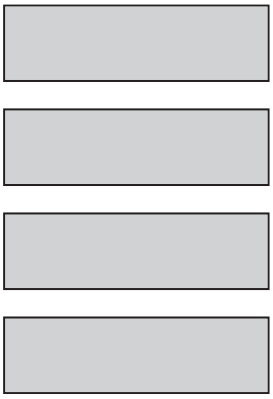

Dan is making a cuboid by fitting shapes together.

Here are four of the faces of the cuboid he is making.

Which other shapes does Dan need to complete his cuboid?
Tick (✓) them.

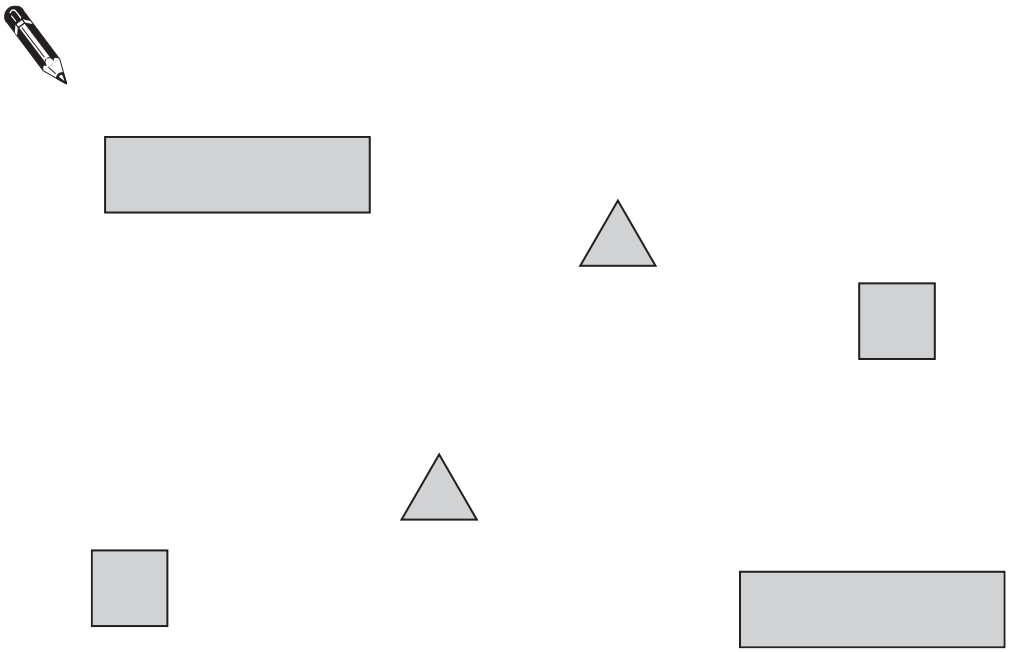

22

1 mark

PrimaryTools.co.uk

PrimaryTools.co.uk

23 Write in the missing digits.

	4	+	5		=	1	0	0

23

1 mark

24

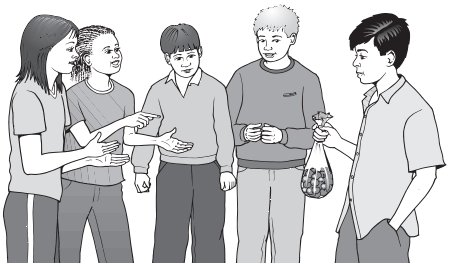

Five children share a bag of cherries.

Each child gets **6** cherries.

There are **3** cherries left over.

How many cherries were in the bag altogether?

24

1 mark

Total out of 3

PrimaryTools.co.uk

PrimaryTools.co.uk

25 There are **21** children in Mr Bell's class.

The number of boys is **one more** than the number of girls.

How many boys and girls are there?

	boys	**and**		**girls**

25

1 mark

26

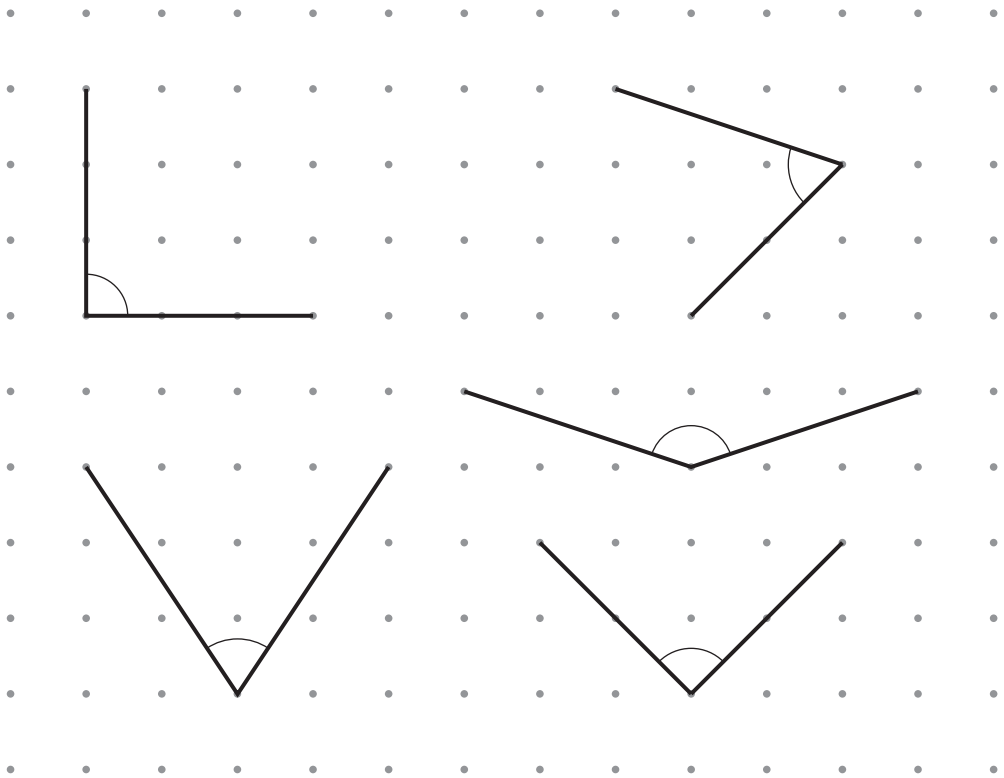

Here are some angles.

Tick (✓) the **two** right angles.

26

1 mark

PrimaryTools.co.uk

PrimaryTools.co.uk

27

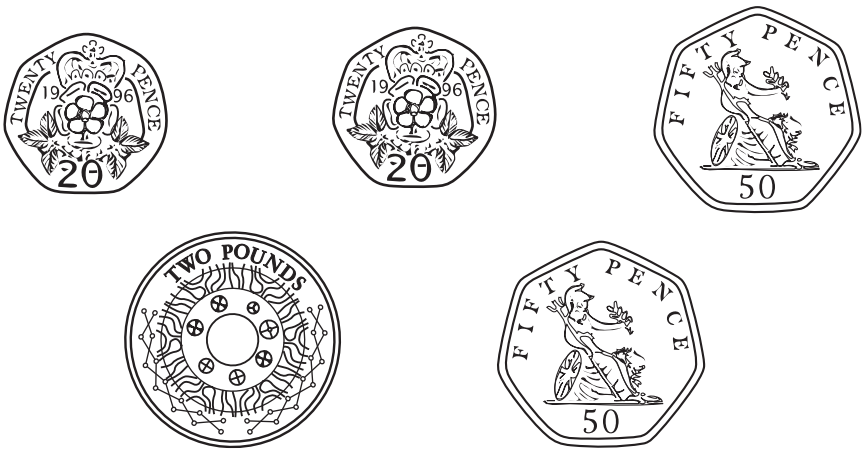

Dan has these coins.

Vijay has £1.50

How much **more** money does Dan have than Vijay?

Show how you work it out.

£

27i

27ii

2 marks

Total out of 4

PrimaryTools.co.uk

PrimaryTools.co.uk

28 Look at this shape.

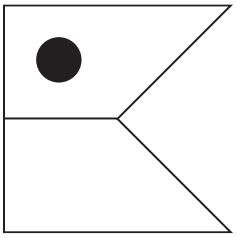

Tick (✓) how it will look after **half a turn**.

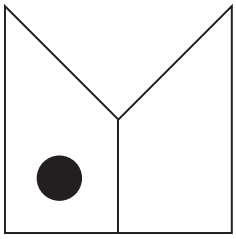

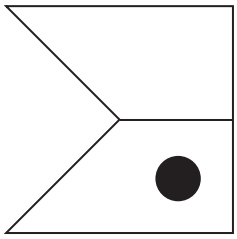

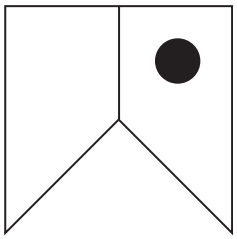

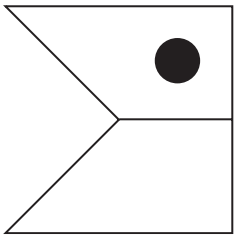

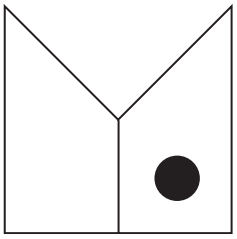

28

1 mark

PrimaryTools.co.uk

PrimaryTools.co.uk

29 Tick (✓) the two divisions that have the **same** answer.

100 ÷ 10	10 ÷ 2
10 ÷ 5	20 ÷ 2

29

1 mark

30

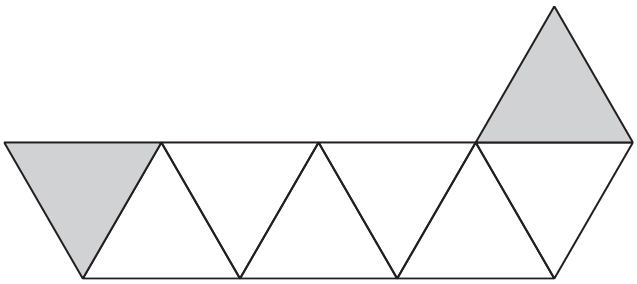

Sarah wants to shade $\frac{3}{4}$ of this shape.

She has shaded **2** triangles.

How many **more** triangles must she shade so that $\frac{3}{4}$ is shaded?

30

1 mark

Total out of 3

PrimaryTools.co.uk

PrimaryTools.co.uk

© Qualifications and Curriculum Authority 2006

QCA/06/1704 QCA, 83 Piccadilly, London W1J 8QA 271473

PrimaryTools.co.uk