PrimaryTools.co.uk

MATHEMATICS

YEAR 4

TEST 4b

LEVELS 3–4

CALCULATOR **NOT** ALLOWED

Total marks

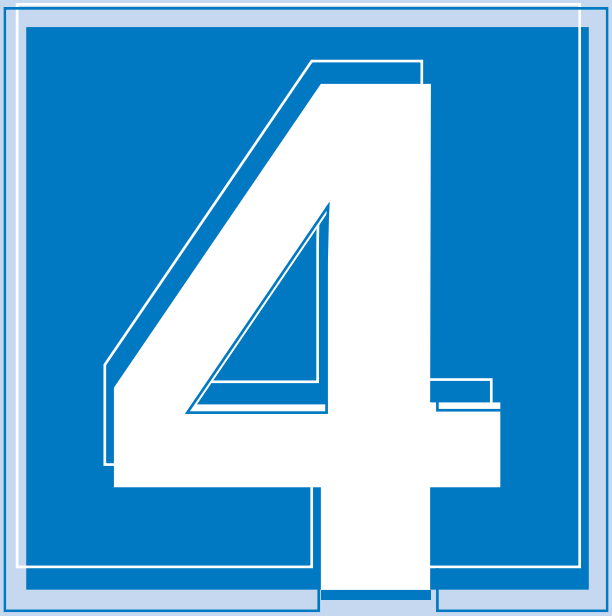

Name	
Class	
School	
Date	

PrimaryTools.co.uk

PrimaryTools.co.uk

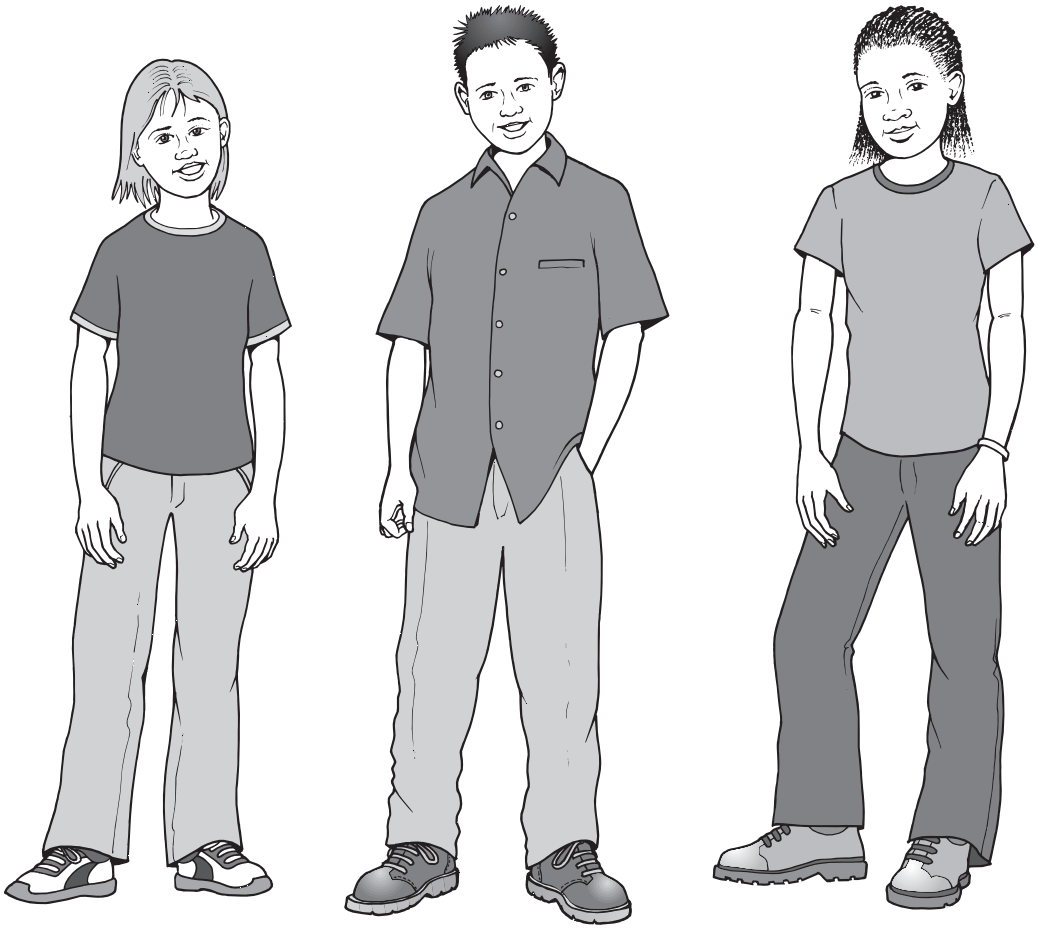

Lauren Zak Jade

PrimaryTools.co.uk

PrimaryTools.co.uk

Getting started

This shows where you need to put the answer.

Some questions have an answer box like this:

Show your **working**. You may get a mark.

For these questions you may get a mark for showing your working.

Practice question

Calculate **15 + 10 + 5**

PrimaryTools.co.uk

PrimaryTools.co.uk

1 Calculate **145 – 83**

1

1 mark

2

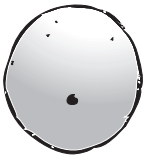

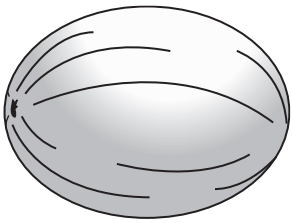

grapefruit
45p each

melons
59p each

Zak has **one** 50p coin and **three** 20p coins.

He buys a grapefruit and a melon.

How much money does he have left?

Show your **working**. You may get a mark.

p

2i

2ii

2 marks

PrimaryTools.co.uk

PrimaryTools.co.uk

3

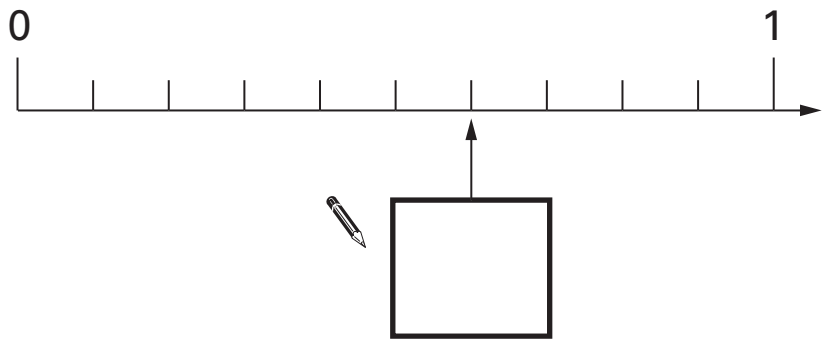

Here is part of a number line.

Write in the missing number.

3

1 mark

4

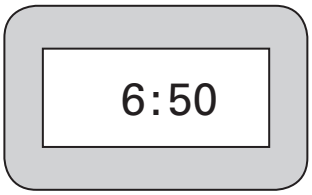

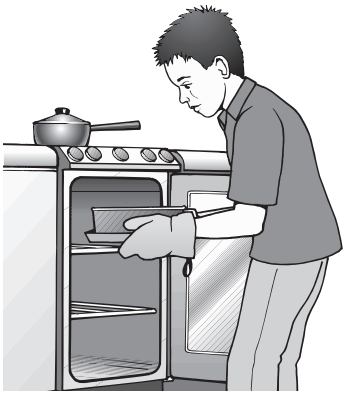

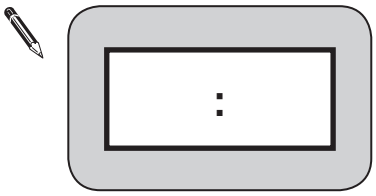

This clock shows the time that Zak puts a cake in the oven.

He takes it out of the oven 50 minutes later.

Write the time on the clock when he takes the cake out.

4

1 mark

Total out of 5

PrimaryTools.co.uk

PrimaryTools.co.uk

5 The table shows the different faces of some 3-D shapes.

Write numbers on the faces to show how many of each there are.

One has been done for you.

3-D shapes	number of faces
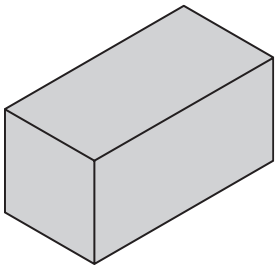 cuboid	2 4
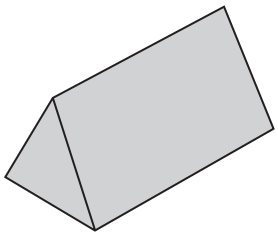 triangular prism	
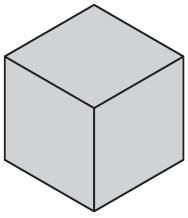 cube	
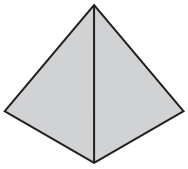 square-based pyramid	

5i

5ii

2 marks

PrimaryTools.co.uk

PrimaryTools.co.uk

6

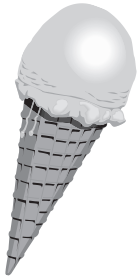

Lauren buys 4 ice creams.

Each ice cream costs 85p.

How much do they cost altogether?

£ _____

6

1 mark

7 The numbers in this sequence increase by 101 each time.

Write in the next two numbers in the sequence.

606 707 808 _____ _____

7

1 mark

Total out of 4 _____

PrimaryTools.co.uk

PrimaryTools.co.uk

8 Three children measure the height of their sunflowers.

Here are their results.

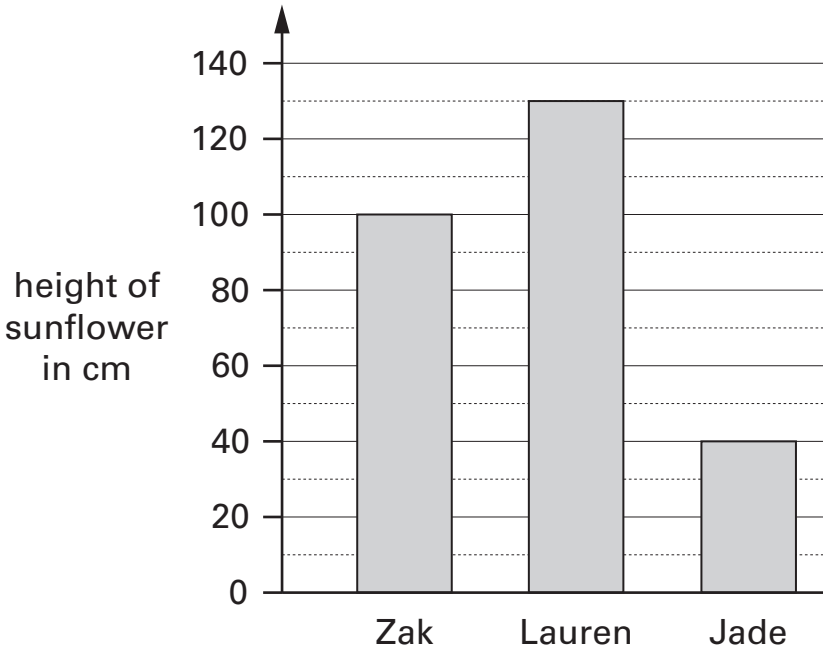

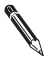

How tall is Lauren's sunflower?

cm

8a

1 mark

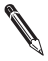

How much **taller** is Zak's sunflower than Jade's?

cm

8b

1 mark

PrimaryTools.co.uk

PrimaryTools.co.uk

9 Here are four number cards.

45	55	67	32

Jade picks the two cards which have a difference of 22

Which cards does she pick?

☐ and ☐

9

1 mark

10

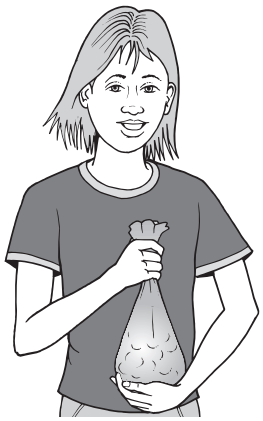

Lauren has some cherries.

She eats 2 of them.

Then she eats half of what is left.

She now has 6 cherries.

How many cherries did she start with?

☐

10

1 mark

Total out of 4 ____

PrimaryTools.co.uk

PrimaryTools.co.uk

11 Here are some numbers.

1 2 3 4 5

Write one of the numbers in each box to make these correct.

$5 \times 6 = 10 \times \square$

$5 \times 6 < 10 \times \square$

11

1 mark

12

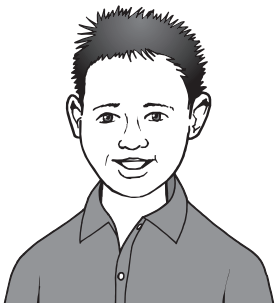

October has 31 days.

On October 24th, Zak says,

'My birthday is exactly two weeks from now'.

Write the date of Zak's birthday.

November

12

1 mark

PrimaryTools.co.uk

PrimaryTools.co.uk

13

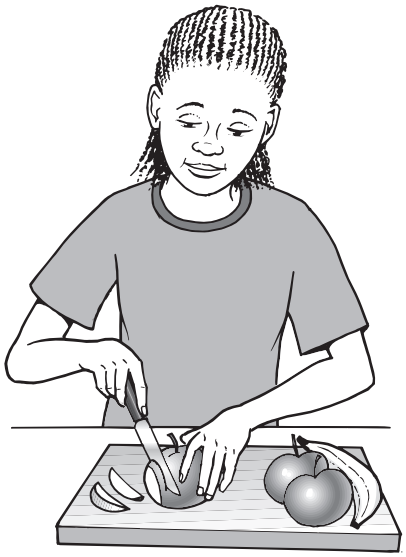

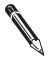

Jade makes fruit salad.

For every **three** apples, she uses **one** banana.

She uses **27** apples.

How many bananas does she use?

13

1 mark

Total out of 3

PrimaryTools.co.uk

PrimaryTools.co.uk

14

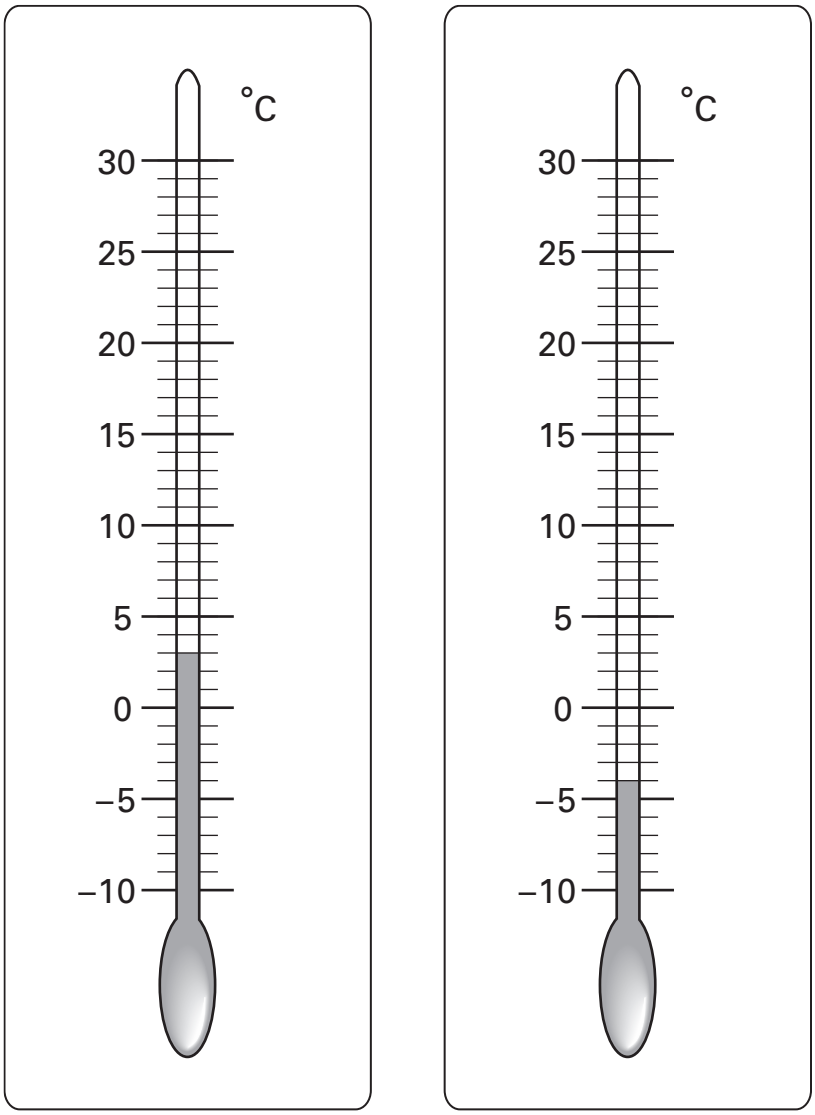

These are the temperatures at noon and midnight on a day in winter.

noon midnight

How many degrees higher is the temperature at noon than at midnight?

degrees

14

1 mark

PrimaryTools.co.uk

PrimaryTools.co.uk

15 Here is a number chart that goes up in fives.

5	10	15	20	25
30	35	40	45	50
55	60	65	70	75
80	85	90	95	100
105	110	115	120	125

The chart continues in the same way.

One of the numbers below will be at the **start** of a **row** on the chart.
Circle the number.

445 455 465 475 485

15a
1 mark

One of the numbers below will be at the **end** of a **row** on the chart.
Circle the number.

345 355 365 375 385

15b
1 mark

Total out of 3

PrimaryTools.co.uk

PrimaryTools.co.uk

16 Zak draws this shape on a grid.

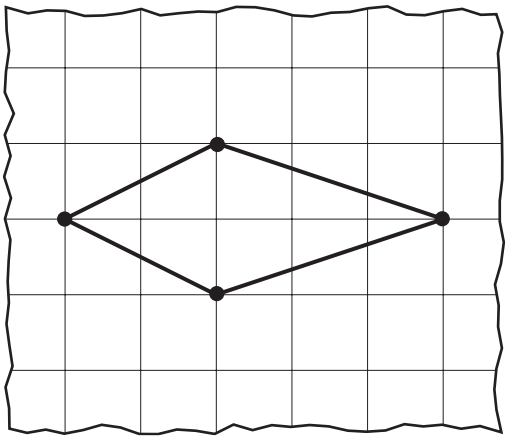

Lauren starts to draw an **identical** shape on the grid below.

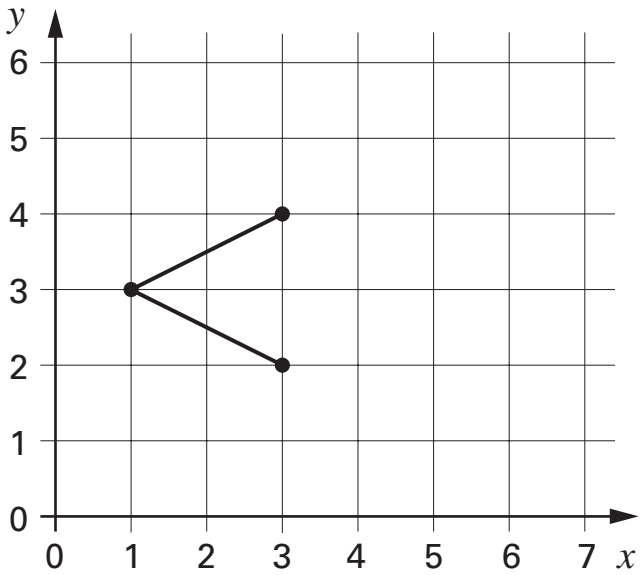

Write the coordinates of the missing point.

(,)

16

1 mark

PrimaryTools.co.uk

PrimaryTools.co.uk

17

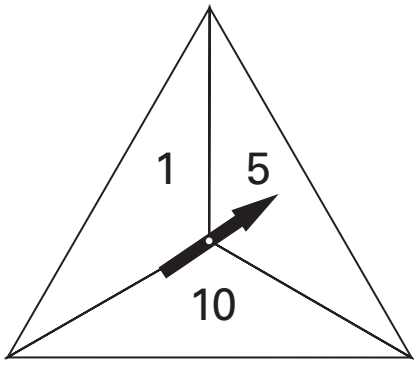

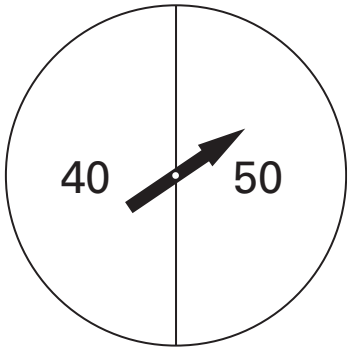

Here are two spinners.

Both pointers are spun and the two scores are added together.

Write **all** the different possible totals.

17i

17ii

2 marks

Total out of 3

PrimaryTools.co.uk

PrimaryTools.co.uk

18

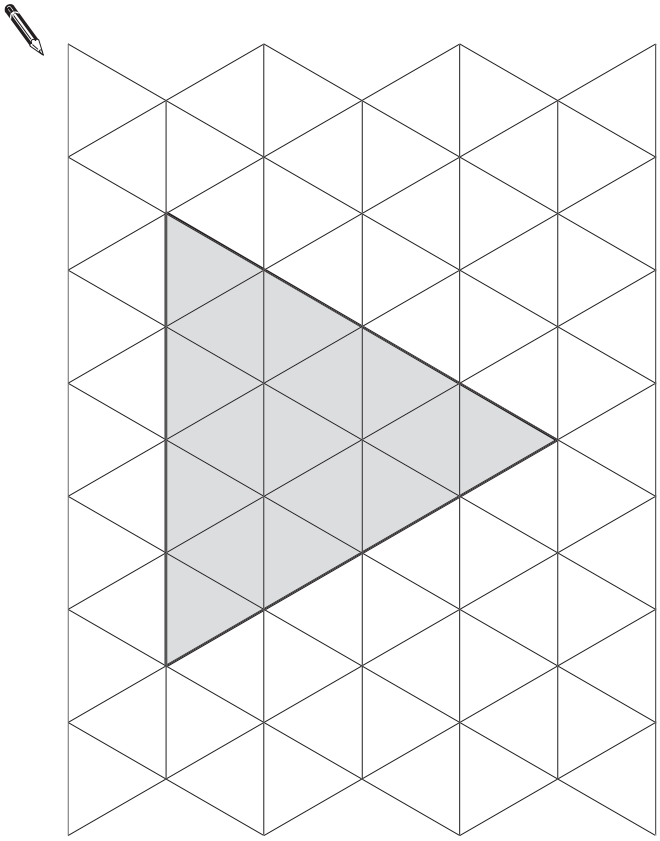

Here is a grid of equilateral triangles.

Draw **all** the lines of symmetry on the shaded triangle.

Use a ruler.

18

1 mark

PrimaryTools.co.uk

PrimaryTools.co.uk

19 A pack of 20 postcards costs £3.60

A single postcard costs 20p.

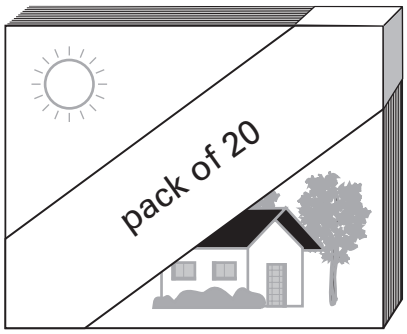

£3.60

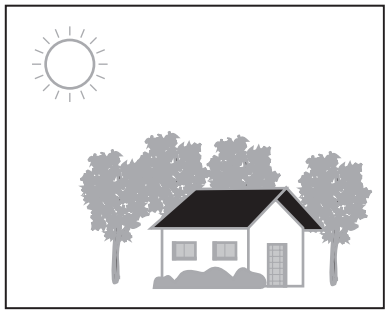

20p

Zak buys **1 pack** of postcards.

Jade buys **20 single** postcards.

Zak says to Jade,

'My postcards cost 40p less than yours'.

Is he correct?
Circle **Yes** or **No**.

Yes / No

Explain how you know.

19

1 mark

Total out of 2

PrimaryTools.co.uk

PrimaryTools.co.uk

20

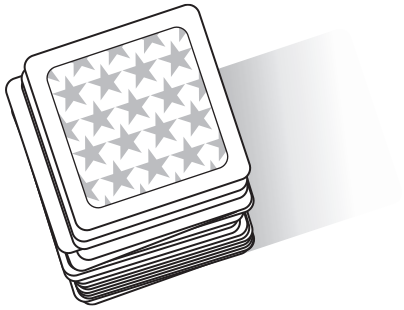

There are **64** picture cards in this pile.

Five children each take the same number of cards.

24 cards are left over.

How many cards does each child take?

Show your **working**. You may get a mark.

20i

20ii

2 marks

PrimaryTools.co.uk

PrimaryTools.co.uk

21

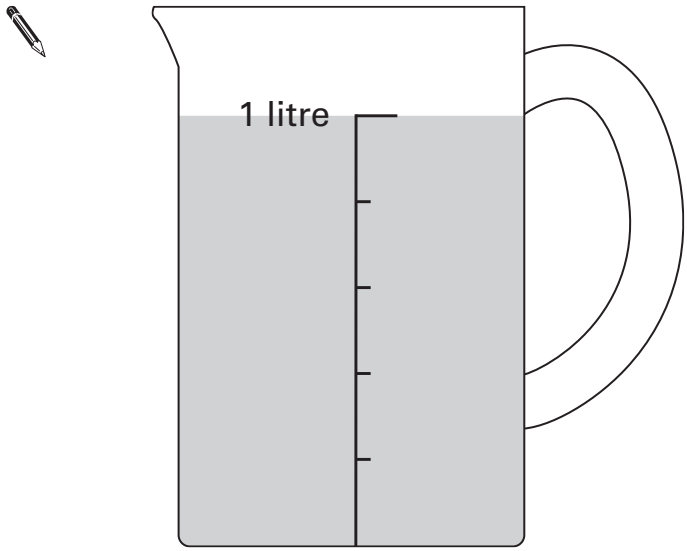

This jug has 1 litre of water in it.

Lauren **pours out** 400 millilitres of water.

Draw an arrow (→) to show the new level of water in the jug.

21

1 mark

22 Write these numbers in order.

One has been done for you.

2.04 0.24

0.4

~~24~~ 4

				24
smallest				largest

22

1 mark

Total out of 4

PrimaryTools.co.uk

PrimaryTools.co.uk

23 Calculate **37 × 80**

23

1 mark

24

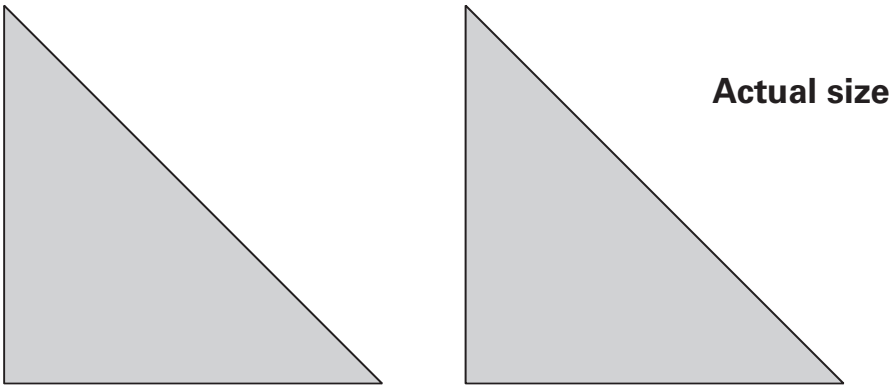

These two triangles are the same.

Jade fits them together to make a **square**.

What is the total length around all the sides of the **square**?

cm

24

1 mark

PrimaryTools.co.uk

PrimaryTools.co.uk

25 This table shows the number of visitors to a library during a week.

	morning	afternoon
Monday	72	95
Tuesday	55	81
Wednesday	closed	closed
Thursday	93	85
Friday	107	126
Saturday	223	295

How many days had a total of **more than 150** visitors?

25

1 mark

Total out of 3

PrimaryTools.co.uk

PrimaryTools.co.uk

26 This statement is **not true**.

'A multiple of 10 added to a multiple of 10 always makes a multiple of 20'

Give an example to show that this statement is **not true**.

_____

26

1 mark

27 Write in the missing numbers.

One has been done for you.

3	→	× 100	→	300
$1\frac{1}{2}$	→	× 100	→	
$\frac{3}{4}$	→	× 100	→	

27

1 mark

PrimaryTools.co.uk

PrimaryTools.co.uk

28 Tick (✓) the two cards that show the **same** weight.

1.5 kilograms	150 grams
15 kilograms	
1 kilogram 50 grams	1500 grams

28

1 mark

29 Write in the missing number.

☐ ÷ 4 = 25 remainder 3

29

1 mark

Total out of 4

PrimaryTools.co.uk

PrimaryTools.co.uk

© Qualifications and Curriculum Authority 2006

QCA/06/1713 QCA, 83 Piccadilly, London W1J 8QA 271488

PrimaryTools.co.uk